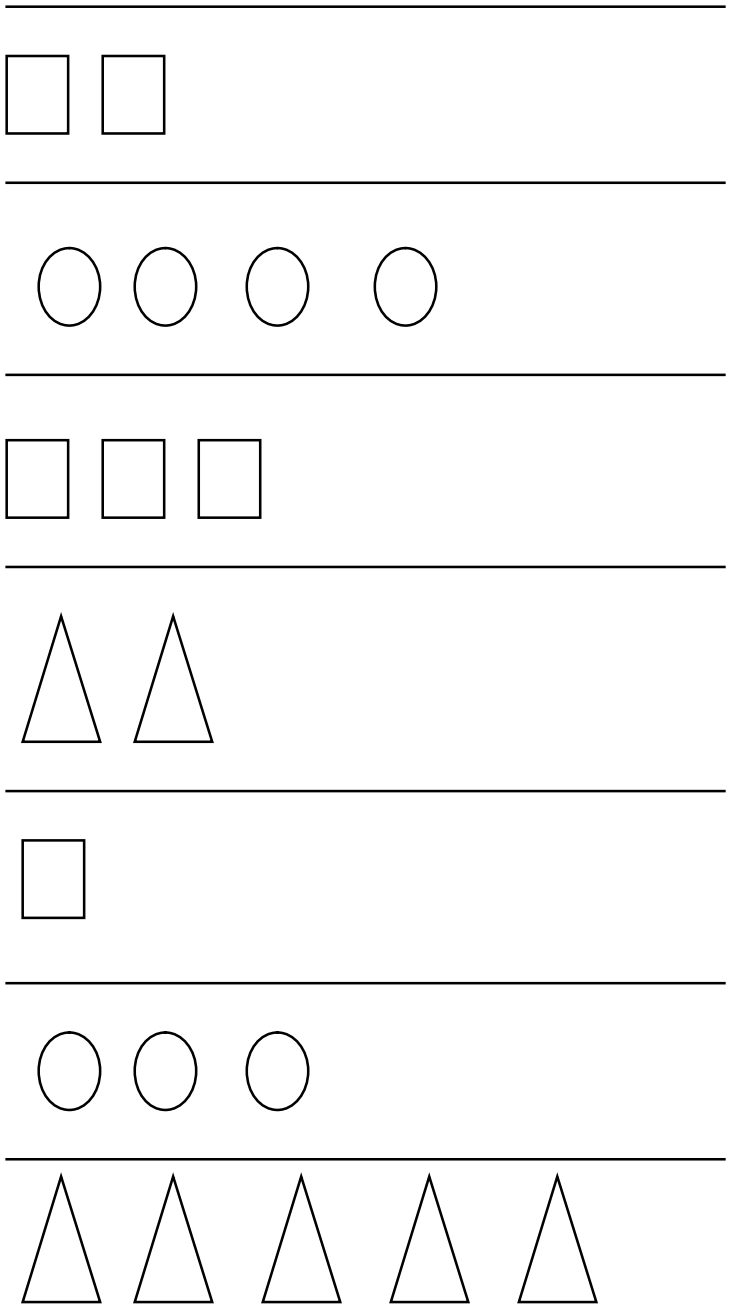

Complete the geometrical drawings up to 5

Complete drawings up to the assigned number.

3	
7	
5	
6	
9	XXXX
8	
10	I I I I I